Make Patterns With 2D Shapes

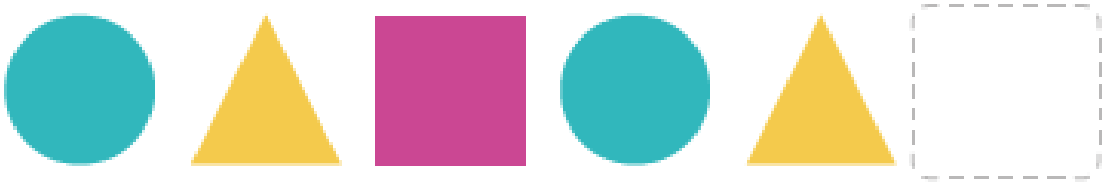

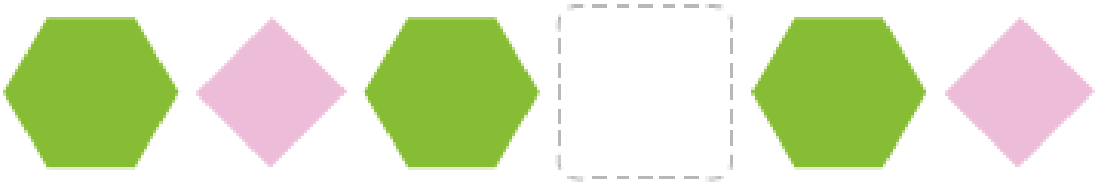

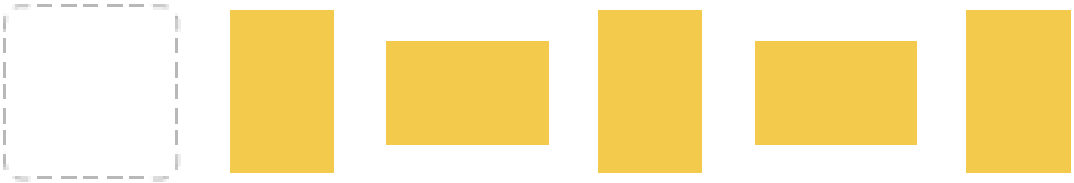

Put a ring around the part of the pattern that repeats.

Draw the missing shape.

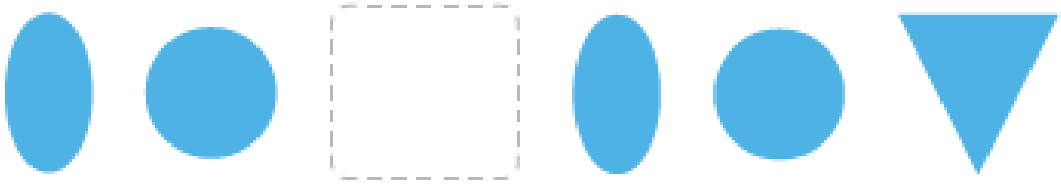

hexagon, square, hexagon, square,
_____, square

Make Patterns With 2D Shapes

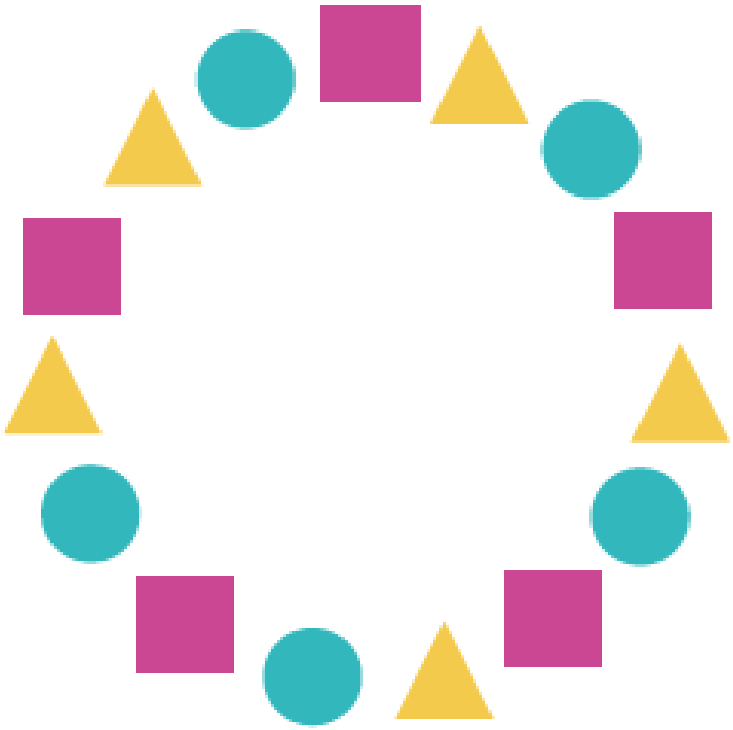

Fran has made a pattern of shapes going round in a circle.

Has she done it correctly?

Explain your answer.

Make your own pattern of 2D shapes going round in a circle.

Make Patterns With 2D Shapes

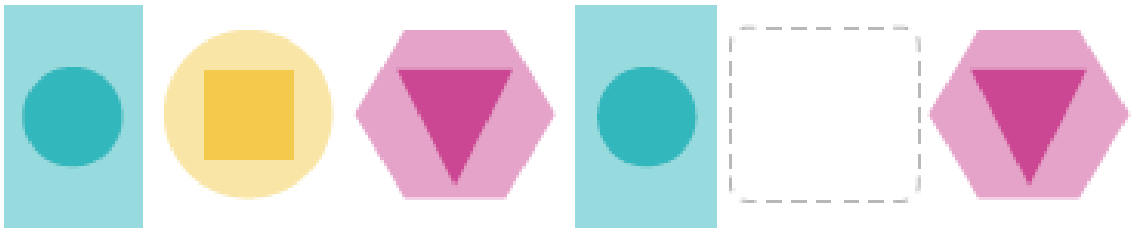

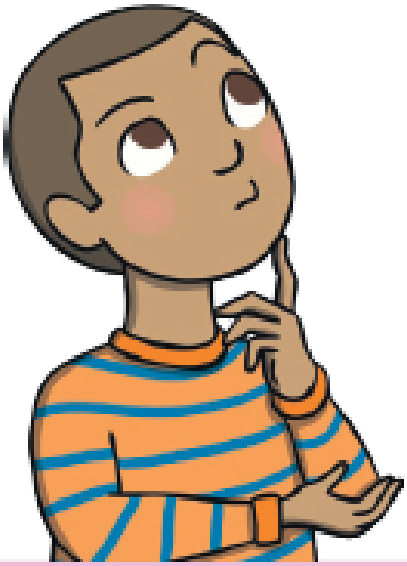

What is the missing shape in this pattern?

What would the next shape be?

What would the 9th shape be?

This is the 12th shape.

True or false?