07.07.21 LO: To understand the value of notes.		
P	I can	CT
	Must: Know the value of different notes.	
	Should: Use different notes to make the same amount.	
	Could: Solve unfamiliar word problems.	

Write the correct value underneath each note.

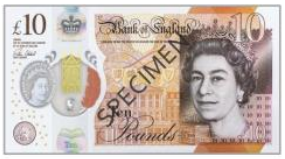	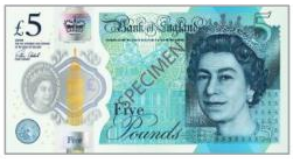	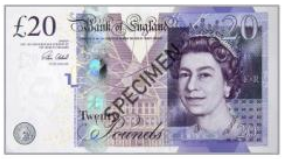

2 Complete the sentences.

a [One] 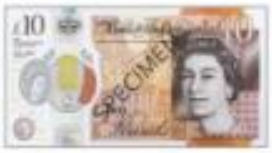 = [ ] 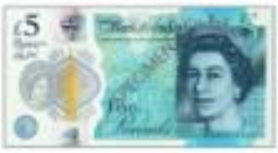

b [ ] 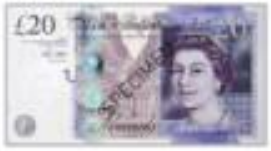 = [Two] 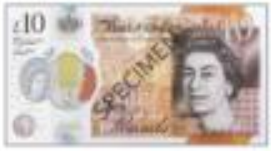

c [ ] 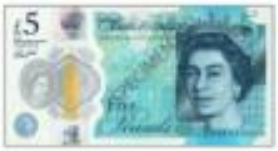 = [ ] 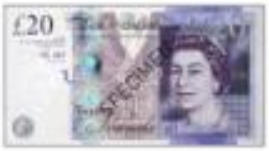

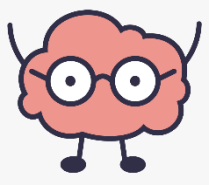

3 Draw the notes that can be used to make the following amounts.

£30	£25	£40

Colour the notes to show the amounts shown.

£10	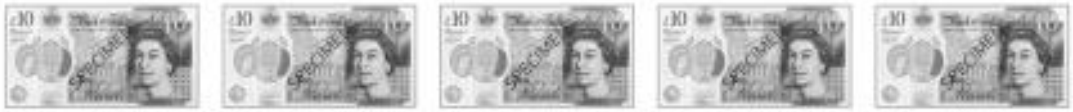
£30	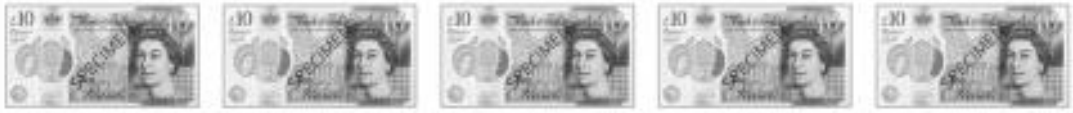
£15	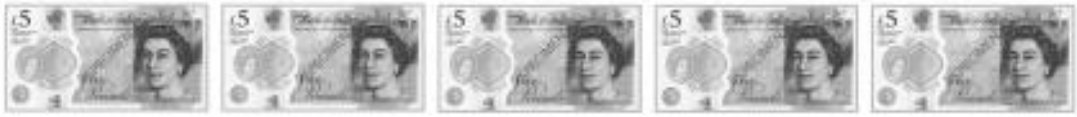
£25	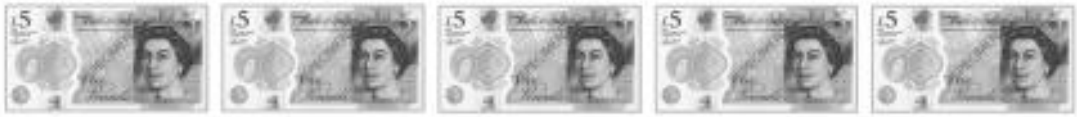
£40	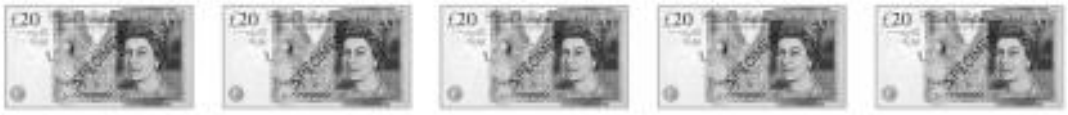
£20	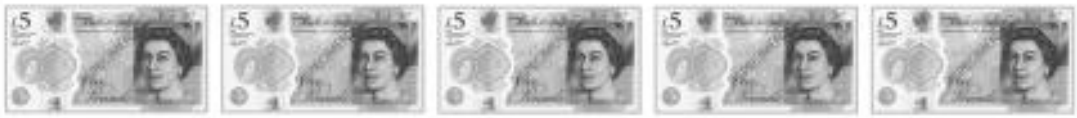
£25	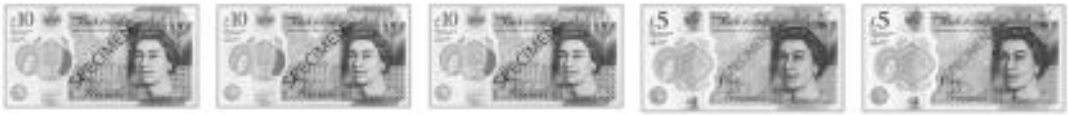
£30	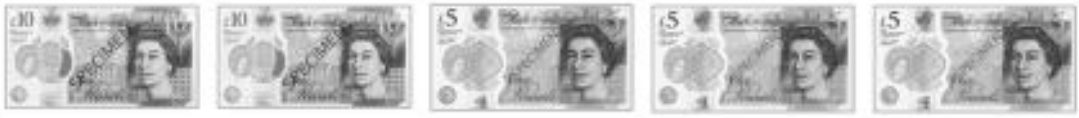