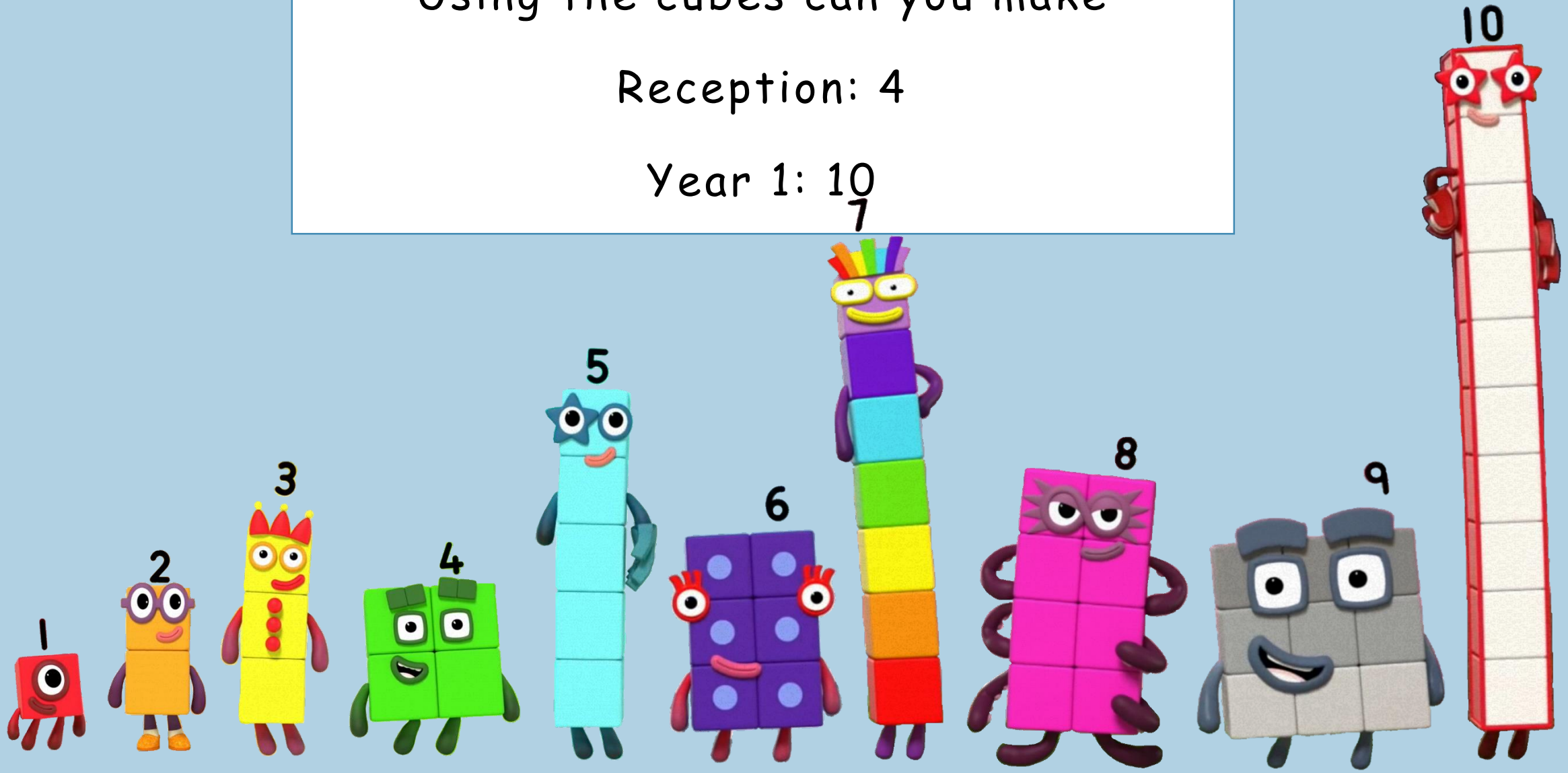

Starter:

Using the cubes can you make

Reception: 4

Year 1: 10

Tuesday 21st September 2021

Reception LO: To recognise the numeral 4 and 5.

Must: Recognise 1,2 and 3.

Should: Identify the numerals for 4 and 5.

Could: Can count objects aloud in 1s.

Year 1 LO: Count backwards from 10.

Must: Count forwards to 10.

Should: Count backwards from 10.

Could: Count backwards from 20.

Lets count to 10!

Now let’s count backwards!

Complete the number track.

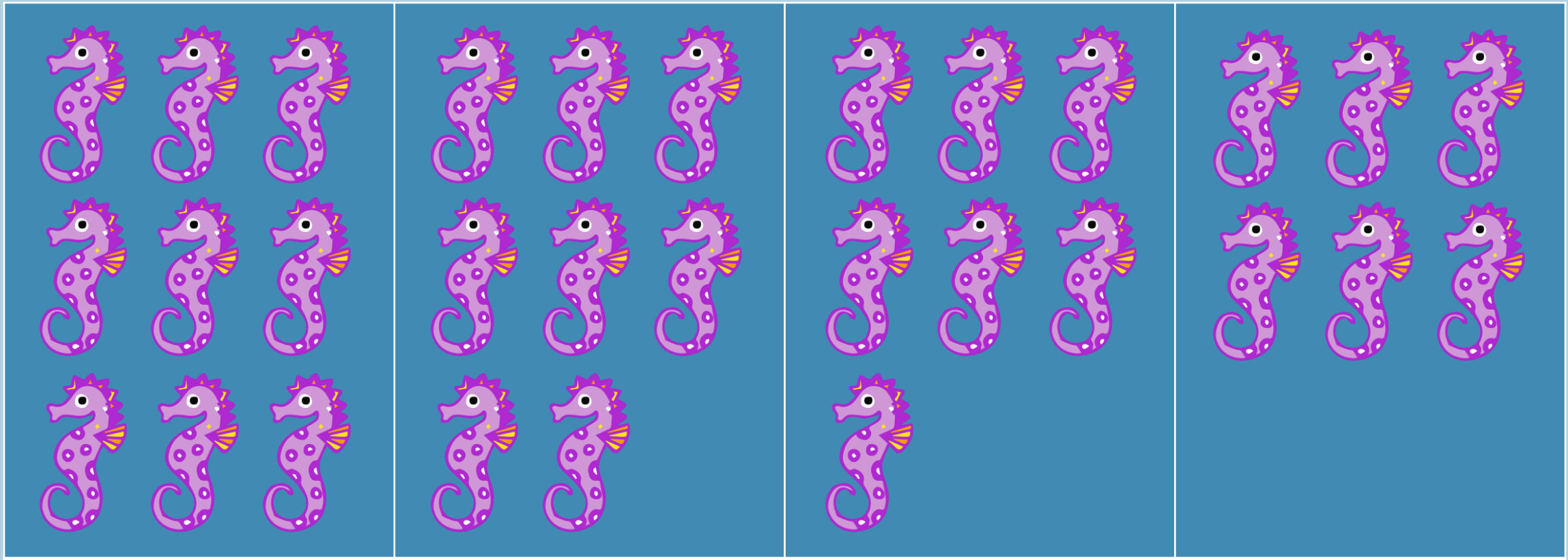

9	8	7	6

Complete the number track.

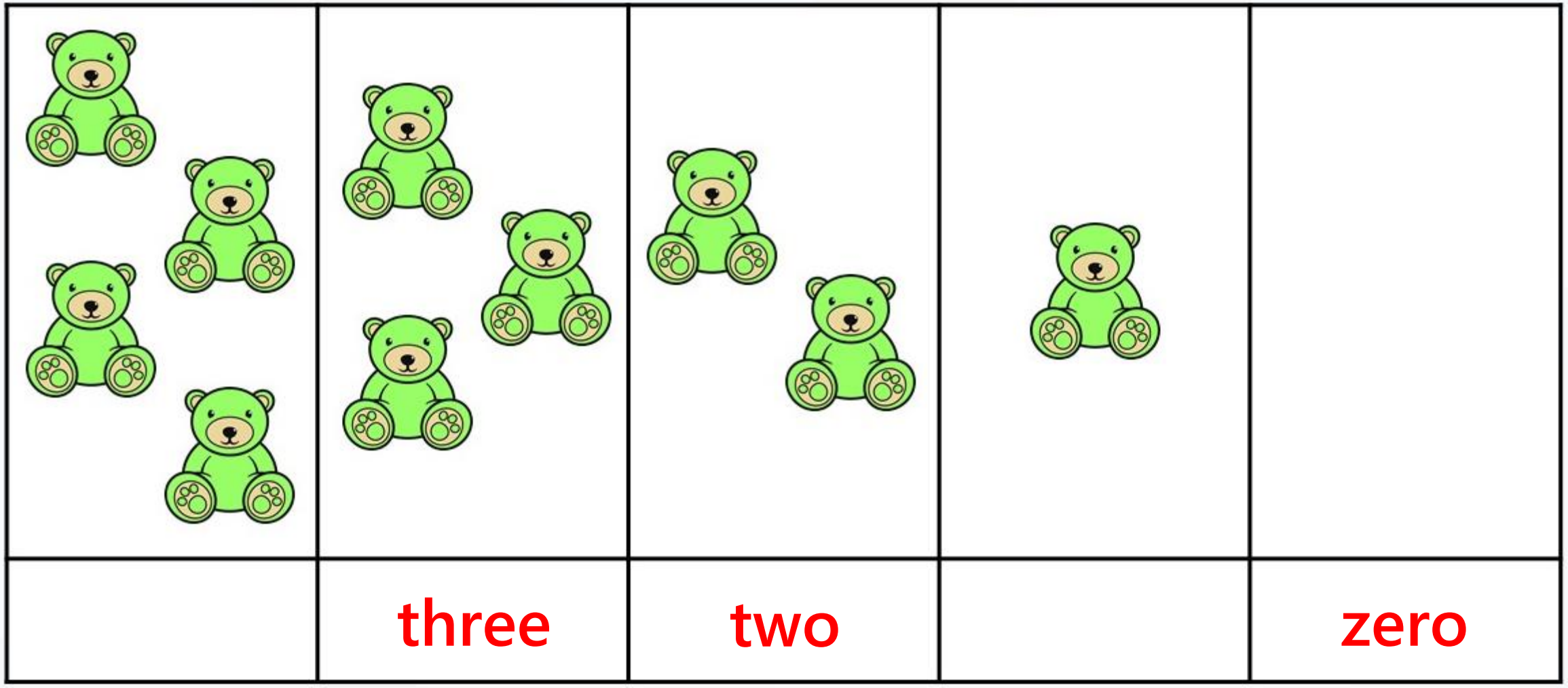

Complete the table below by filling in each column.

Numeral	5	4	3	2	1
Word	five	four	three	two	one
Picture	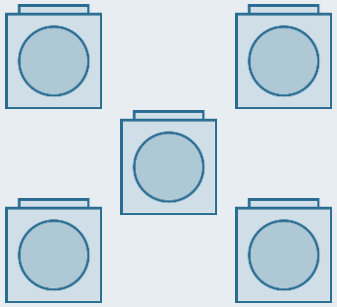	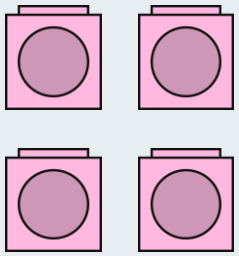	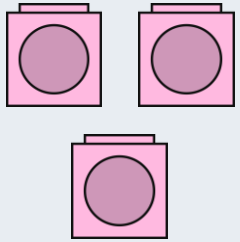	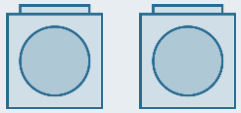	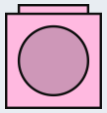

Arrange these digit cards in order counting backwards.

6	7	9	5	8
9	8	7	6	5

Arrange the frames to show counting back in ones.

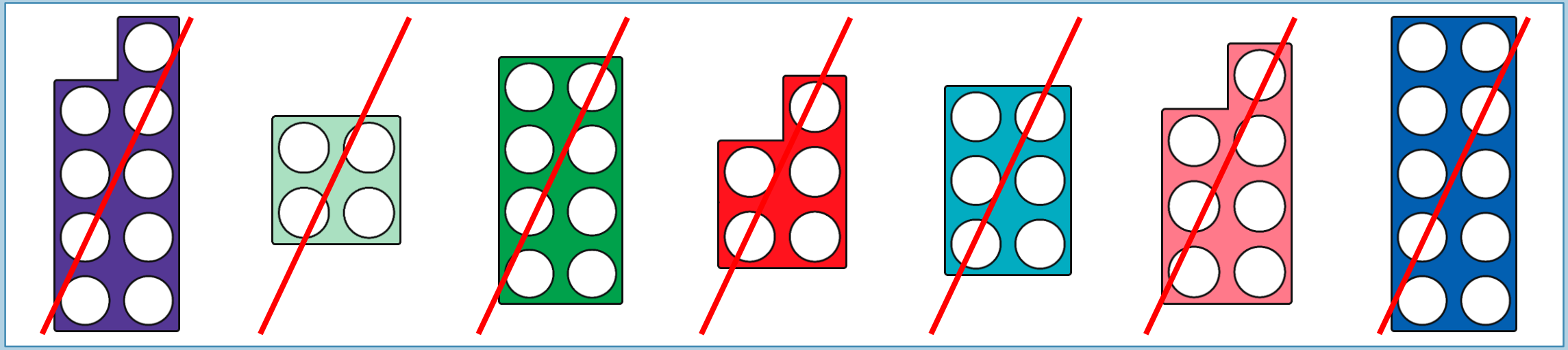

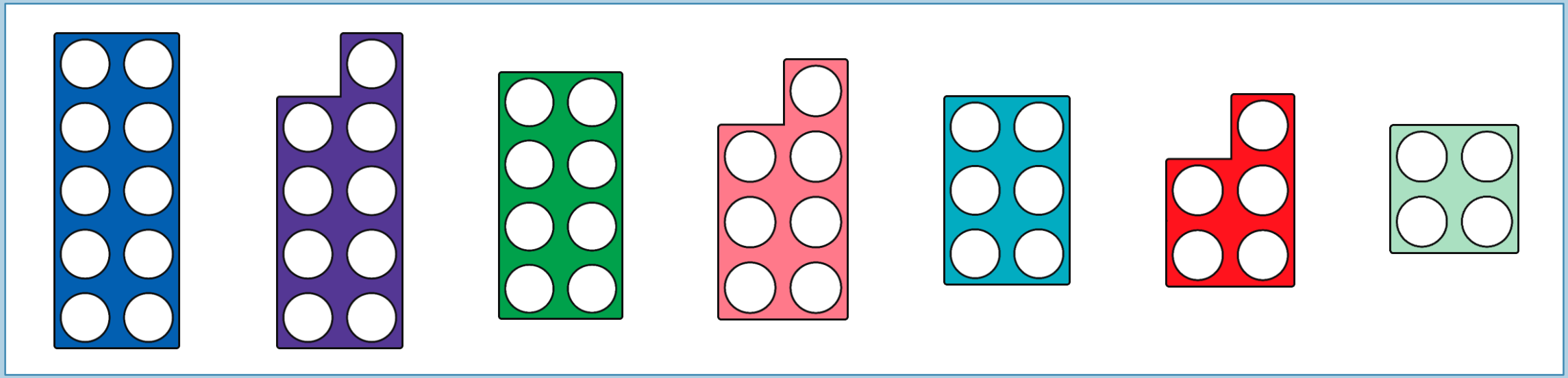

Your Task:

Cut and stick representations of the numbers before and after the middle number.

Remember you can use a numberline!

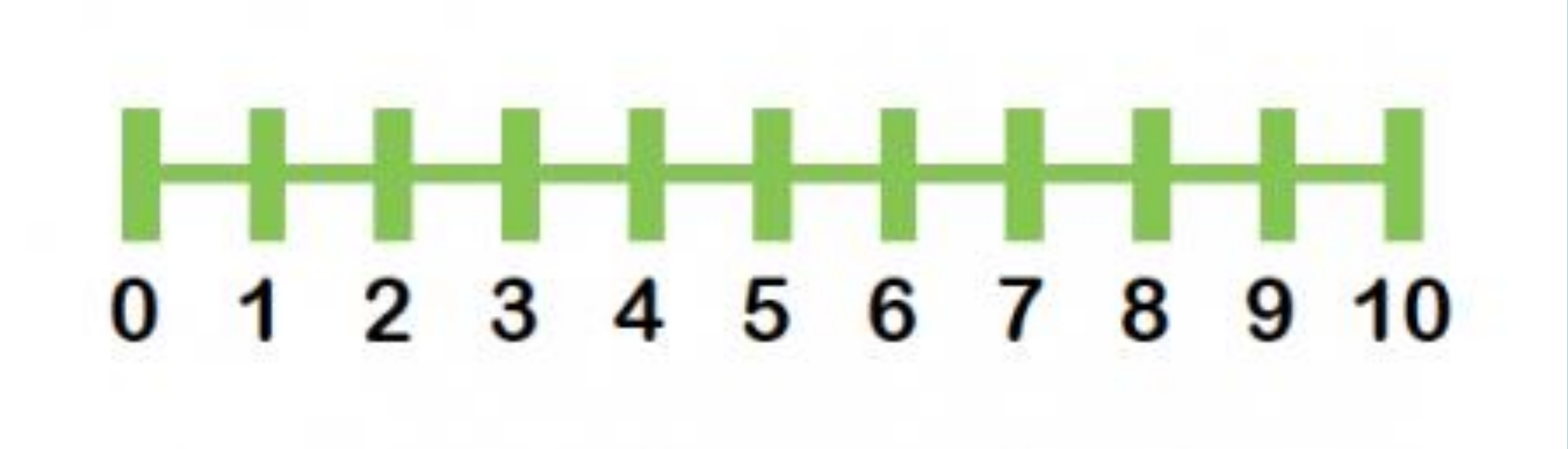

NEXT STEP

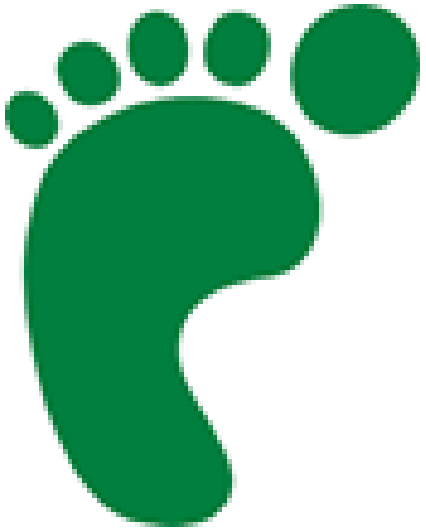

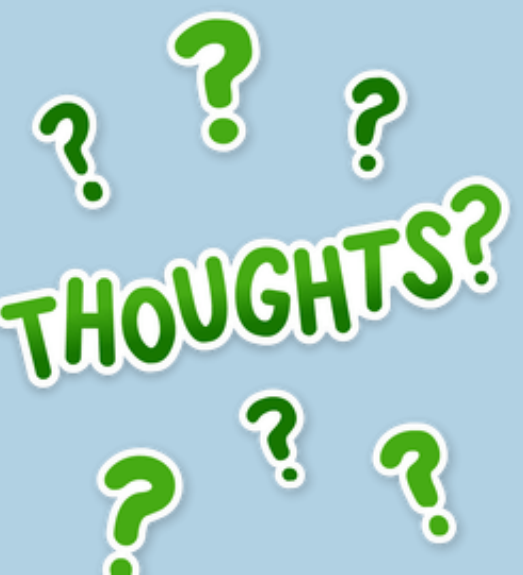

Sort the number cards going **backwards** from **10**.

Put the numbers in the correct order.