3D Shapes and Their Faces

1. How many faces does a square-based pyramid have?

_____

2. What shape are the faces?

_____

3. Draw the faces below:

4.

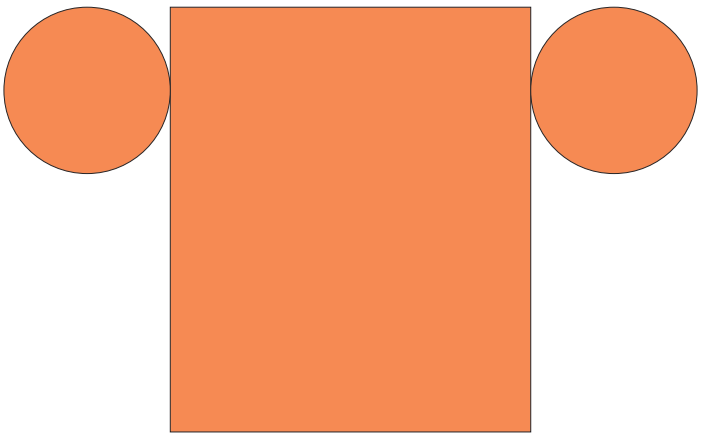

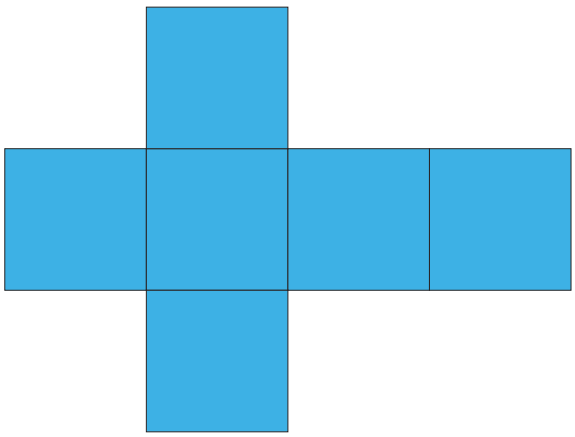

Look at the nets below. What 3D shapes do they make when folded?

twinkl.co.uk

5. How many faces does a cuboid have?

_____

6. What shape are the faces?

_____

7. Draw the faces below:

twinkl.co.uk