Ten-Frame Number Representation and Formation 11 to 20 Activity

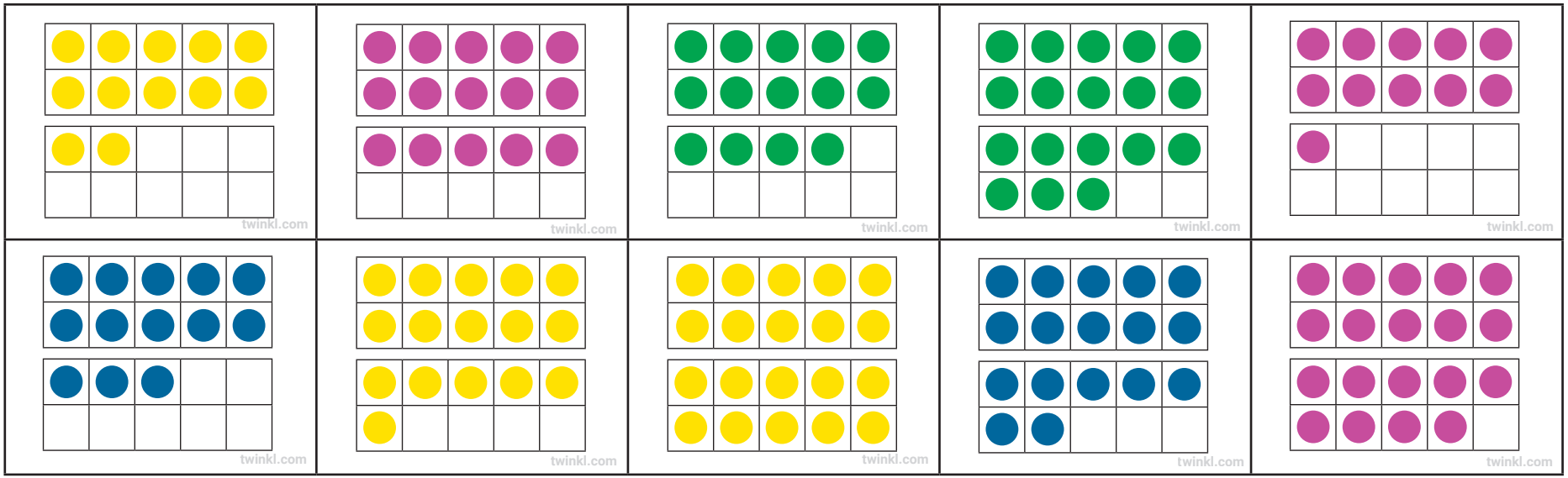

Practise forming the numerals 11 to 20. Then, find the ten-frame picture which represents the number and match it to the numeral.

11	12	13	14	15

16	17	18	19	20

twinkl.com
twinkl.com
twinkl.com
twinkl.com
twinkl.com
twinkl.com
twinkl.com
twinkl.com
twinkl.com
twinkl.com