Complete and incomplete circuits

Think about the circuits in the diagrams below; are they complete (bulb will light) or incomplete (bulb will not light)?

Circuit	Complete or Incomplete?
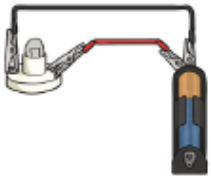	
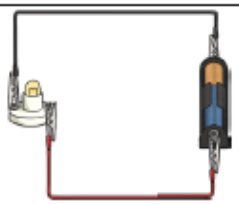	
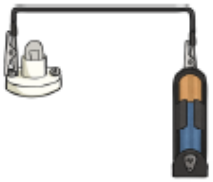	
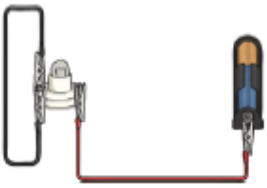	

What is the difference between the complete and incomplete circuits?