Arrays

Cut and stick the repeated addition to the correct picture.

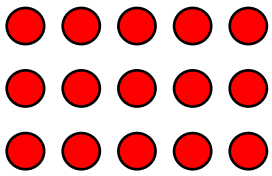	
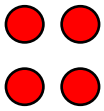	
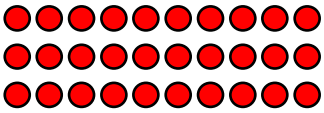	
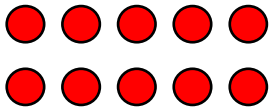	
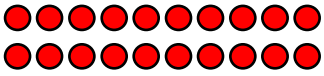	
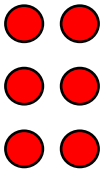	

5 + 5 = ___

10 + 10 = ___

2 + 2 + 2 = ___

10 + 10 + 10 = ___

2 + 2 = ___

5 + 5 + 5 = ___

© Primary Stars Education

Answers - Arrays

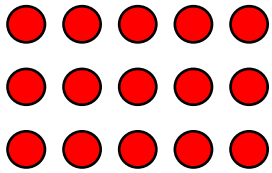	5 + 5 + 5 = 15
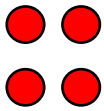	2 + 2 = 4
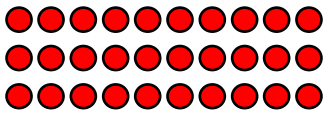	10 + 10 + 10 = 30
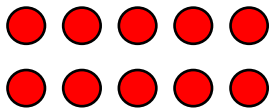	5 + 5 = 10
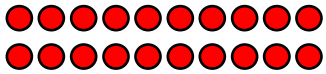	10 + 10 = 20
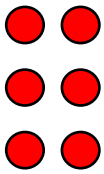	2 + 2 + 2 = 6

© Primary Stars Education